1 More 1 Less

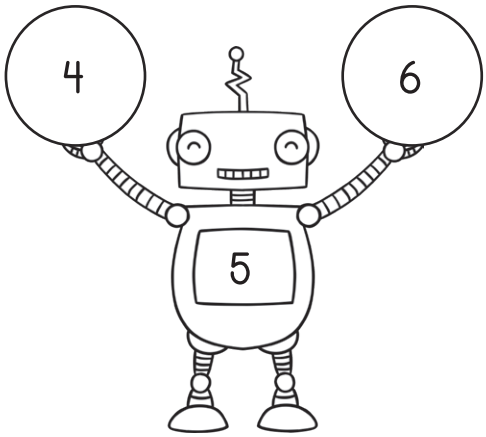

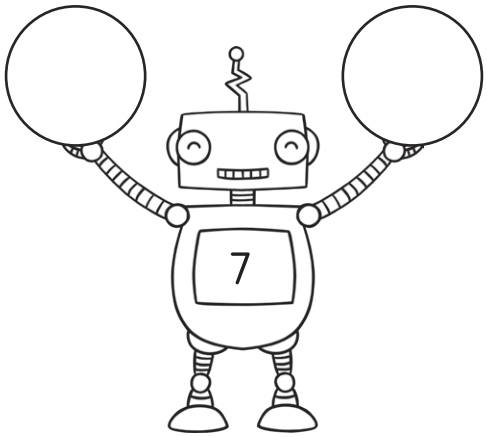

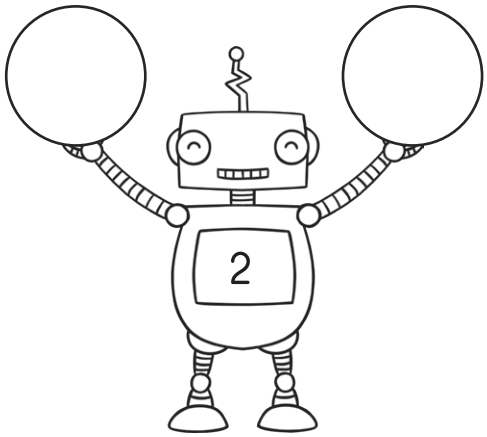

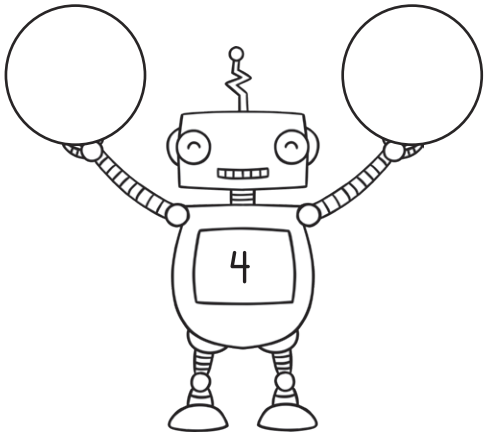

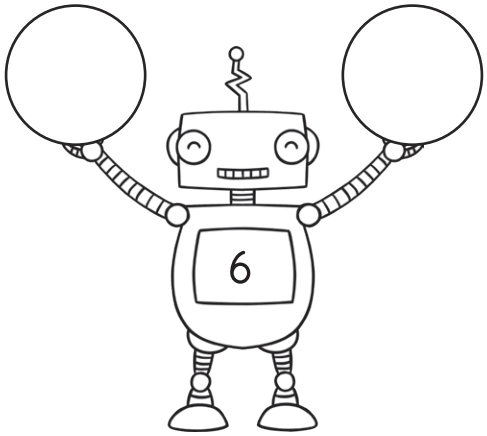

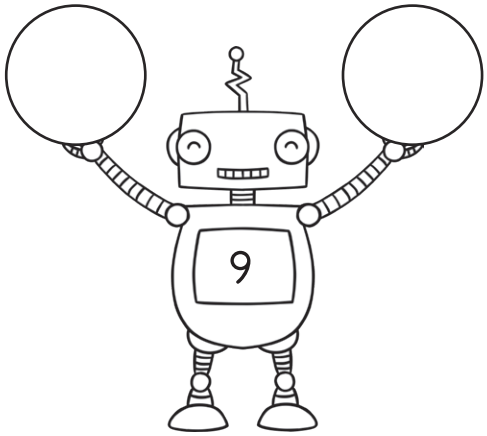

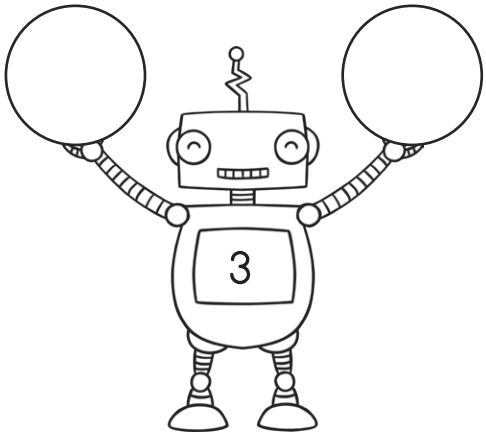

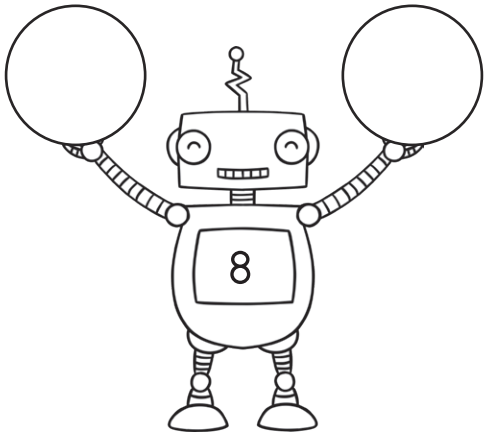

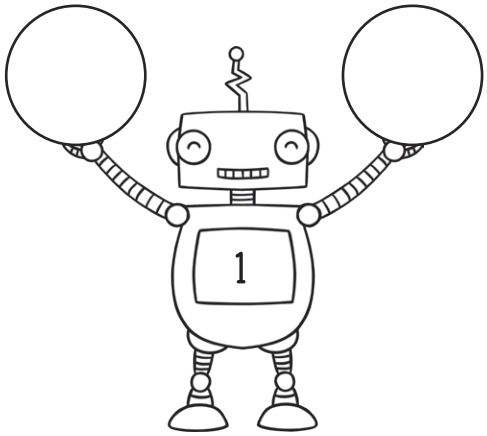

Can you find 1 more than and 1 less than the number in the robot's tummy?

E.g.

1 More 1 Less

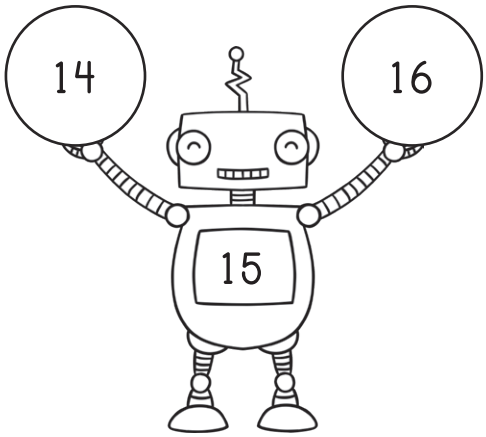

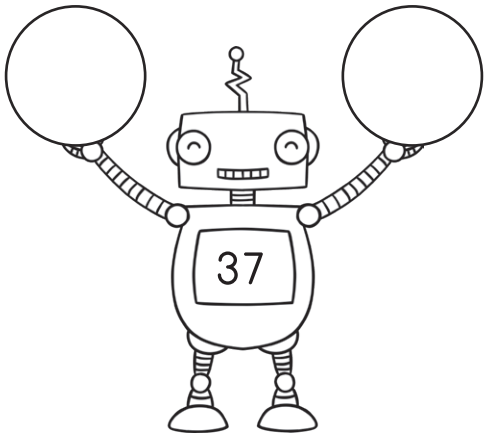

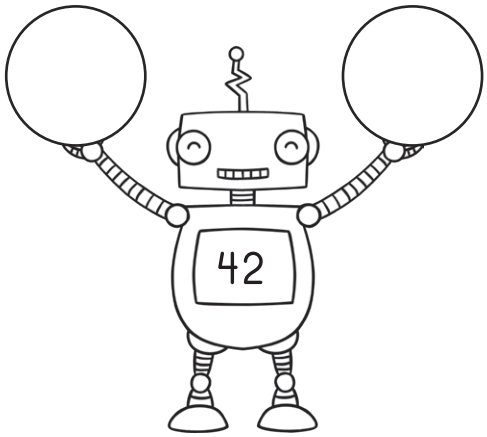

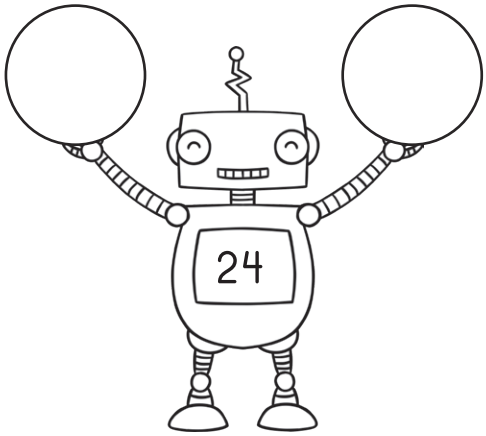

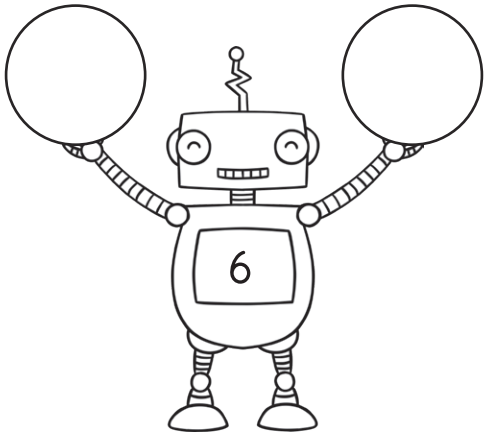

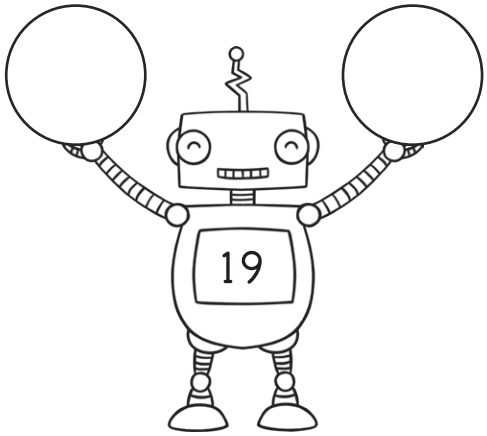

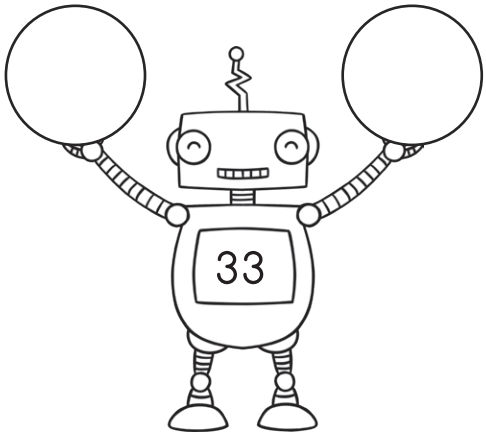

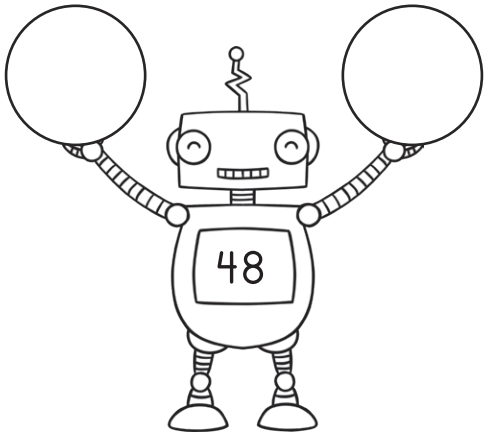

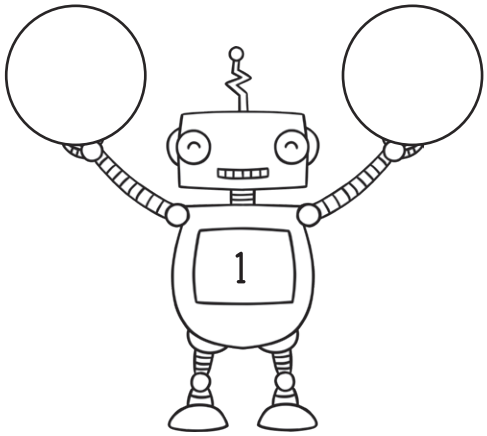

Can you find 1 more than and 1 less than the number in the robot's tummy?

E.g.

1 More 1 Less

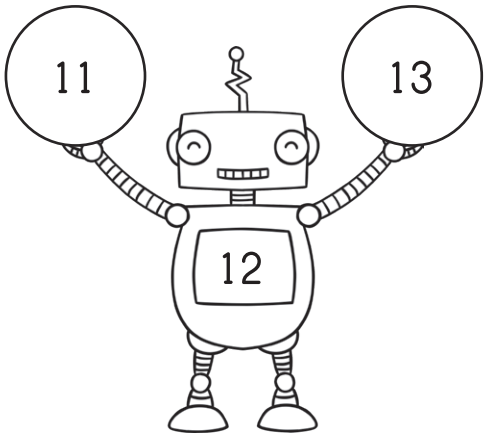

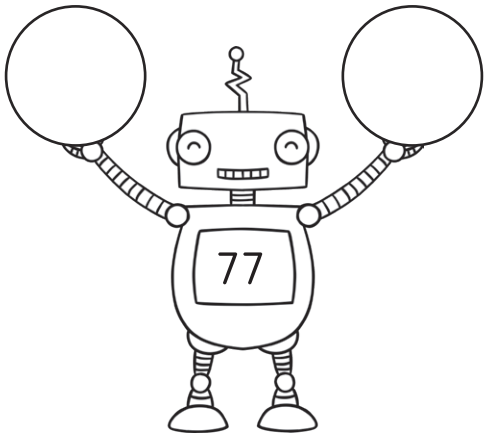

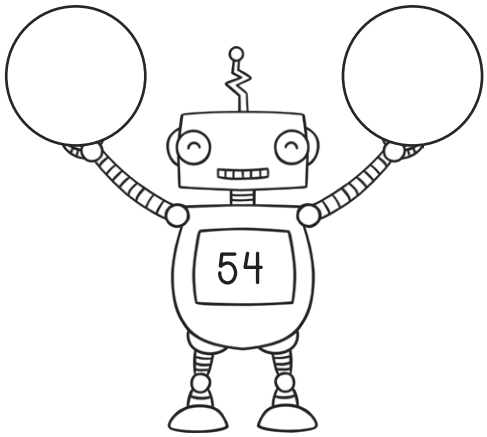

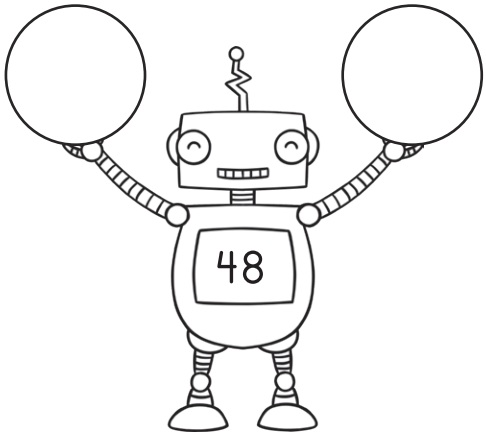

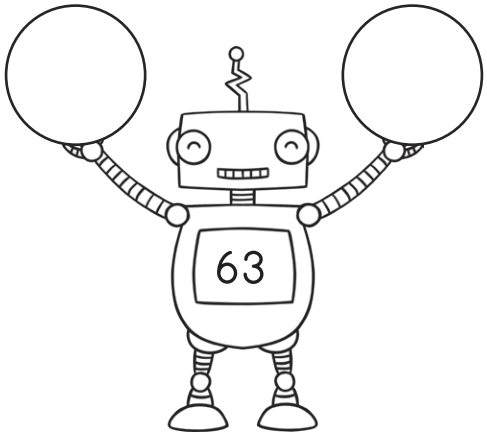

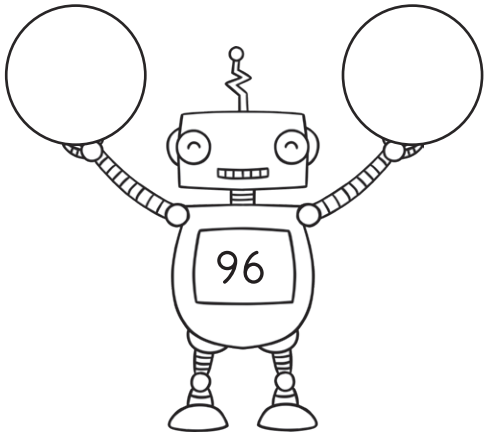

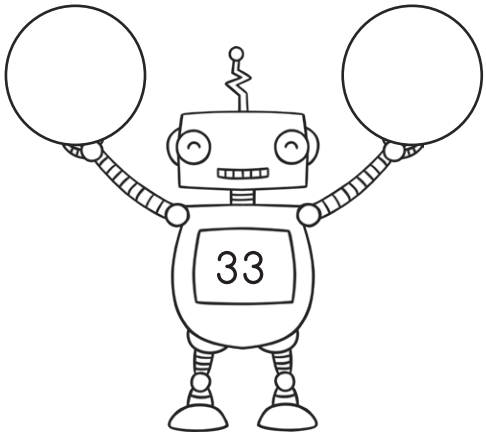

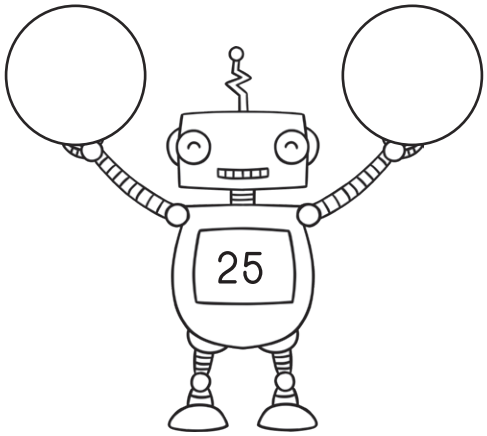

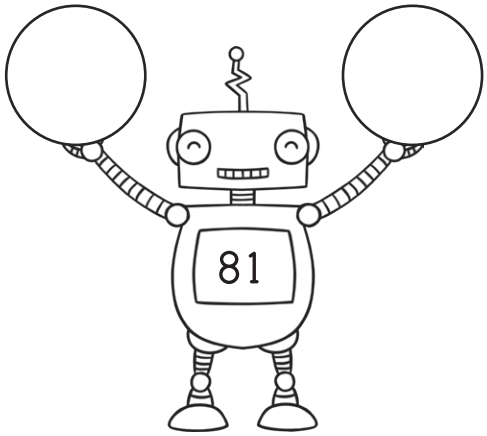

Can you find 1 more than and 1 less than the number in the robot's tummy?

E.g.